2D Shapes

Join the dots to make 2D shapes as asked.

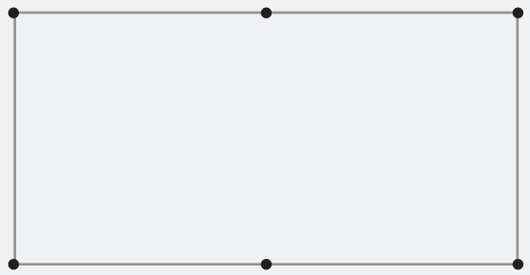

A rectangle.

a)

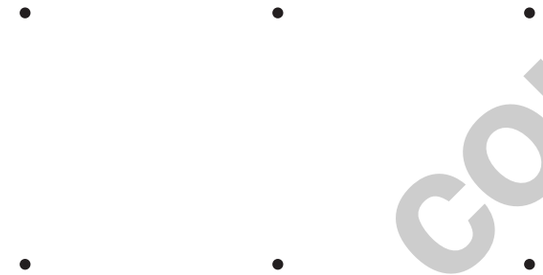

Two triangles.

b)

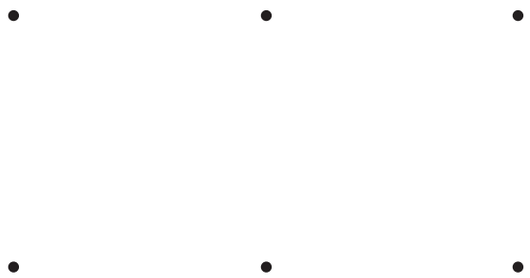

A triangle.

c)

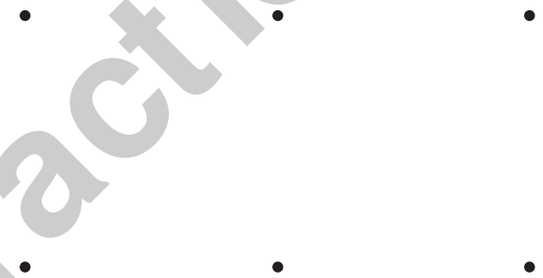

A square and triangle.

d)

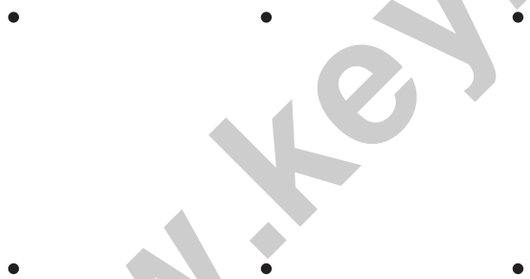

A square.

e)

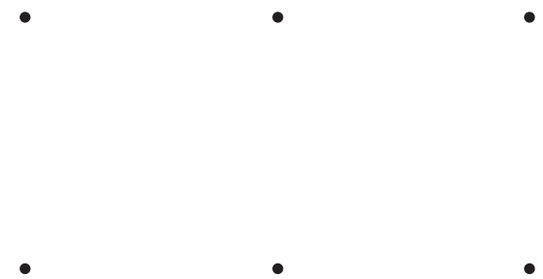

Four triangles.

f)

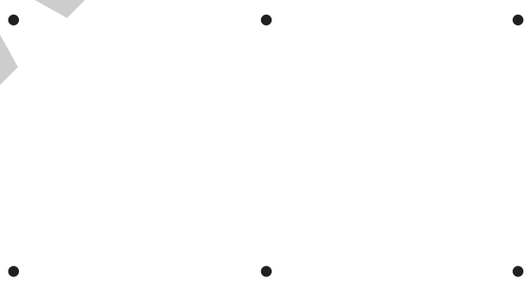

Two squares.

g)

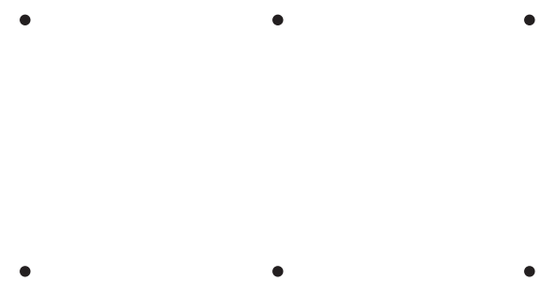

Three triangles.

www.key2practice.com

3D Shapes

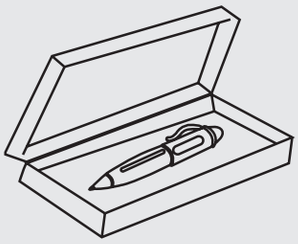

Write the name of 3D shapes of the picture given below.

Cuboid

a)

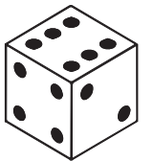

b)

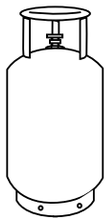

c)

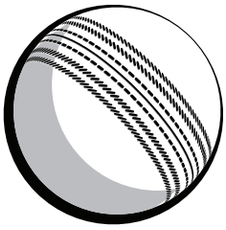

d)

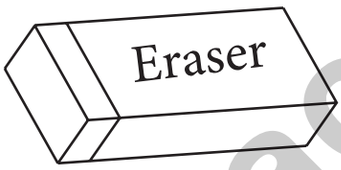

e)

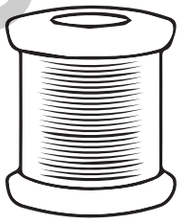

f)

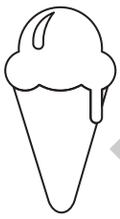

g)

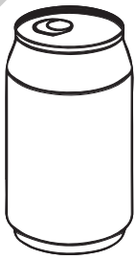

h)

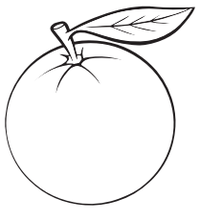

i)

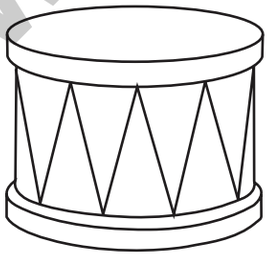

j)

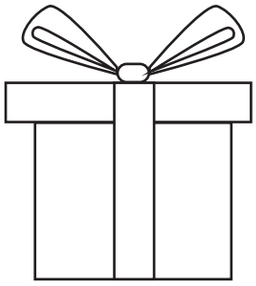

k)

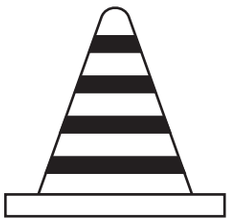

www.key2practice.com