2D Shapes

Note:- A square corner always measures 90°.

Check the corners with the help of a ruler to determine if the following shapes have square corner or not ? Write yes or no accordingly.

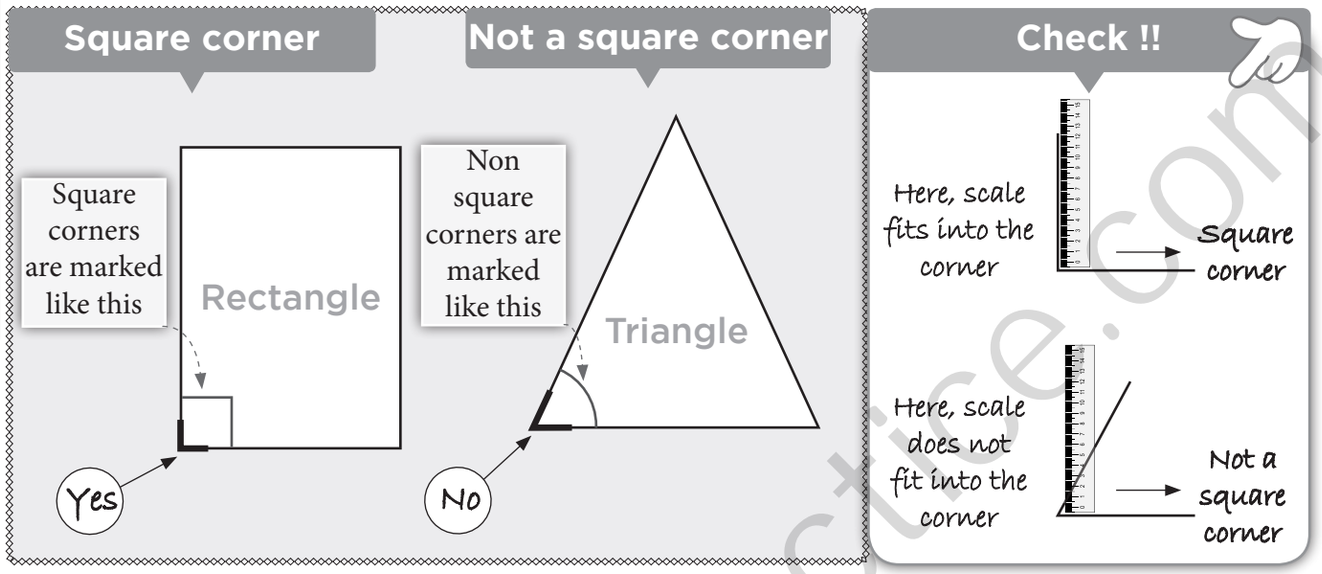

a)

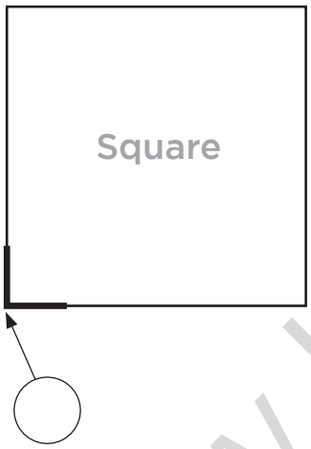

b)

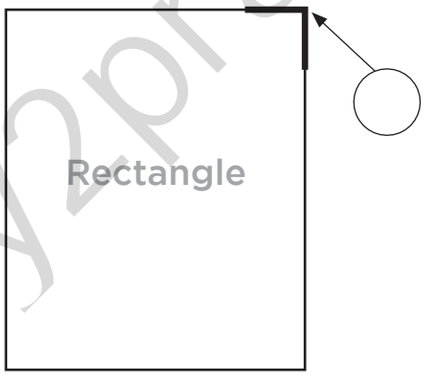

c)

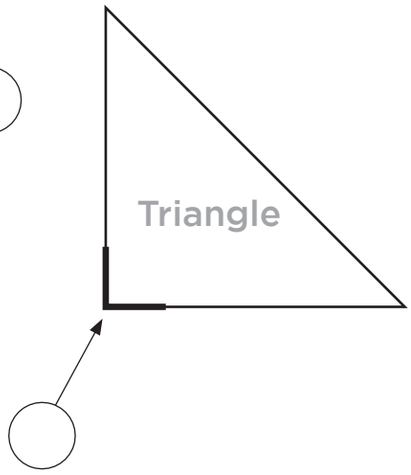

d)

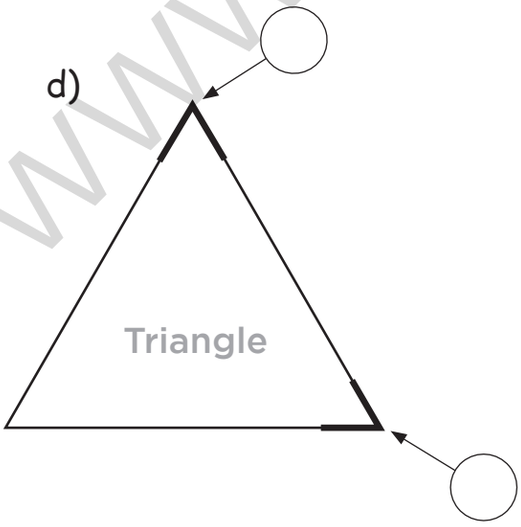

e)

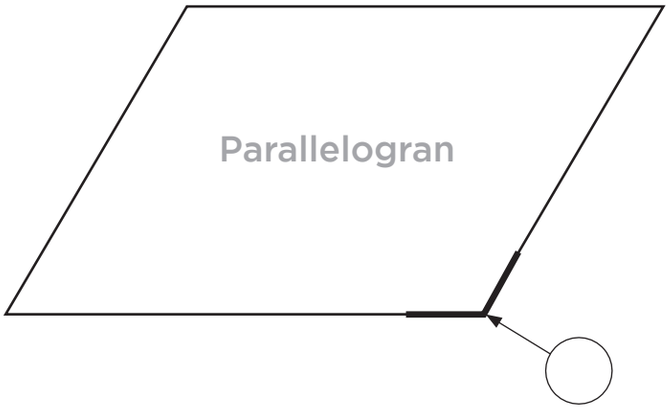

www.key2practice.com

Same shape and Same size

Check if the given figures have same shape / same size. Tick (✓) Yes or No accordingly.

Do they have same shape ?

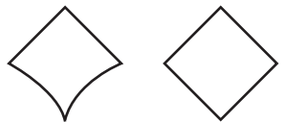
✓ Yes / No

a) 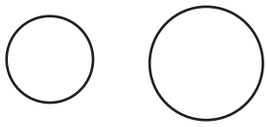
Yes / No

b) 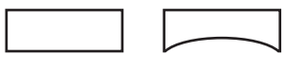
Yes / No

c) 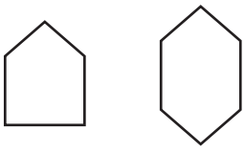
Yes / No

d) 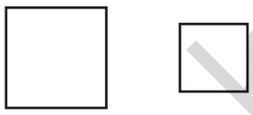
Yes / No

e) 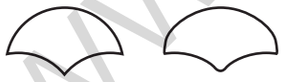
Yes / No

f) 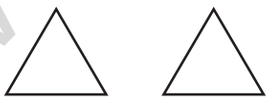
Yes / No

g) 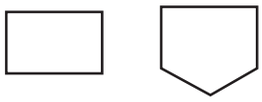
Yes / No

Do they have same size ?

h) 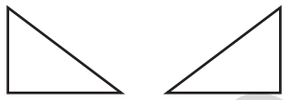
Yes / No

i) 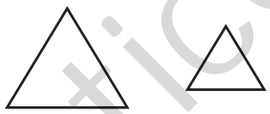
Yes / No

j) 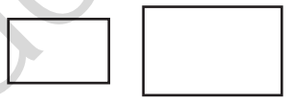
Yes / No

k) 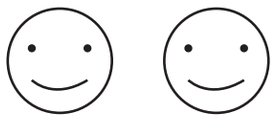
Yes / No

l) 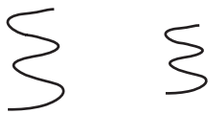
Yes / No

m) 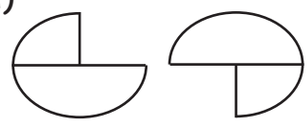
Yes / No

n) 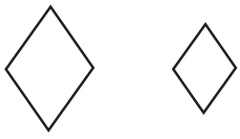
Yes / No

o) 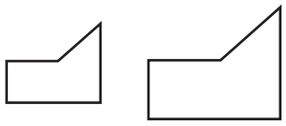
Yes / No

www.key2practice.com