Taller and Shorter

Fill in the blanks with appropriate words. (shorter/taller)
Use hand spans to select the appropriate word.

Example

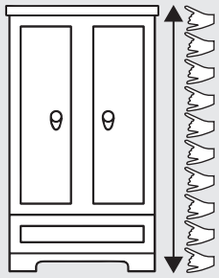

The height of dressing mirror is shorter than the height of wardrobe.

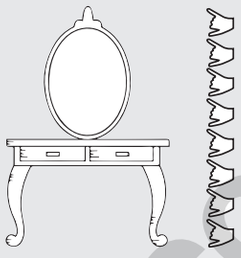

a)

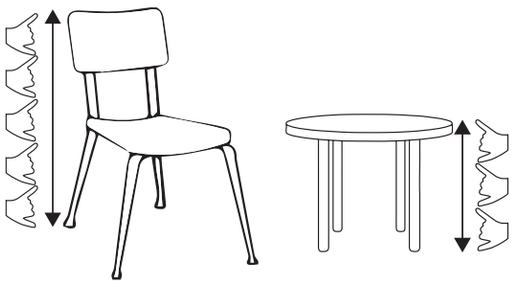

The height of table is _____ than the height of chair.

b)

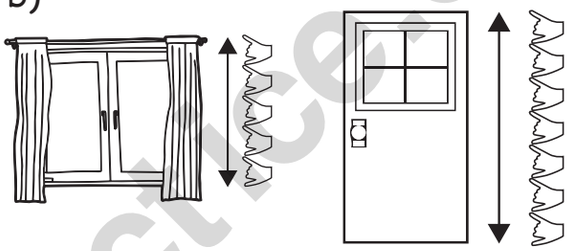

The height of window is _____ than the height of door.

c)

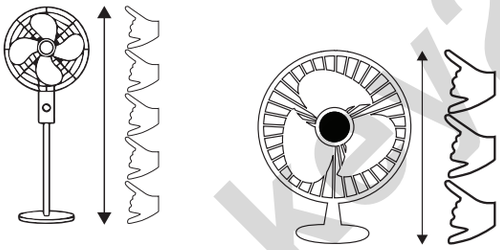

The pedestal fan is _____ than the table fan.

d)

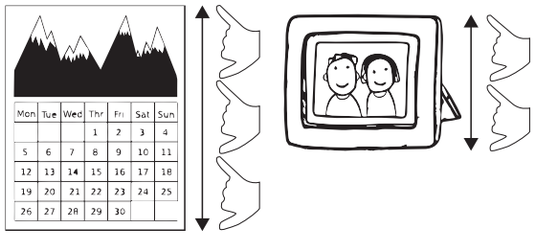

The photo frame is _____ than the calendar.

e)

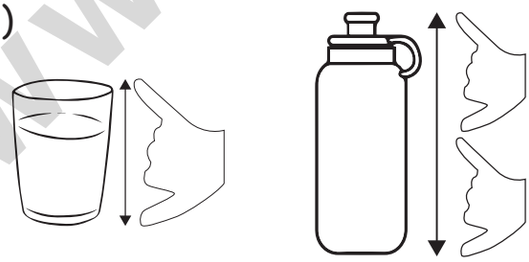

The glass is _____ than the tumbler.

f)

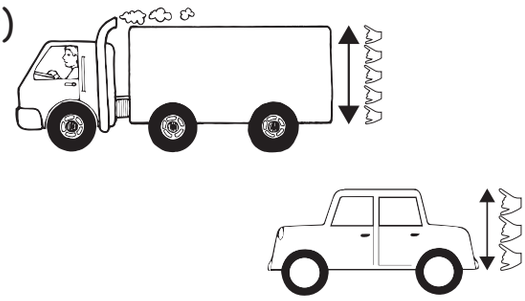

The truck is _____ than the car.

www.key2practice.com

Thick and Thin

Choose the correct option by observing the thickness of the given object.

Which of the following object is thinner than the 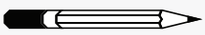 .

1) 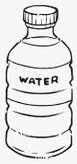

✓2) 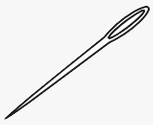

3) 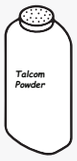

4) 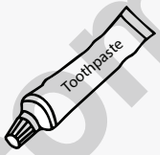

a) Which of the following object is thicker than the 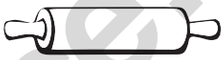 .

1) 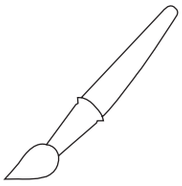

2) 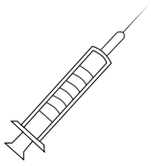

3) 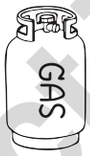

4) 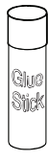

b) Which of the following object is thinner than the 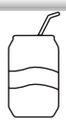 .

1) 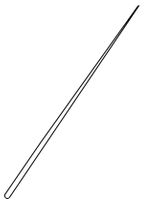

2) 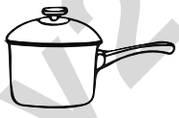

3) 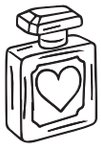

4) 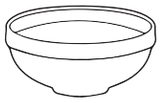

c) Which of the following object is thinner than the 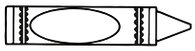 .

1) 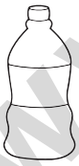

2) 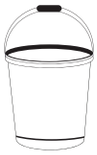

3) 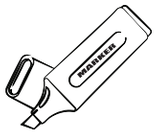

4) 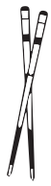

d) Which of the following object is thicker than the 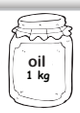

.

1) 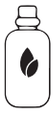

2) 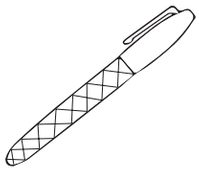

3) 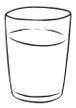

4) 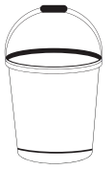

www.key2practice.com