Identification of Notes and Coins

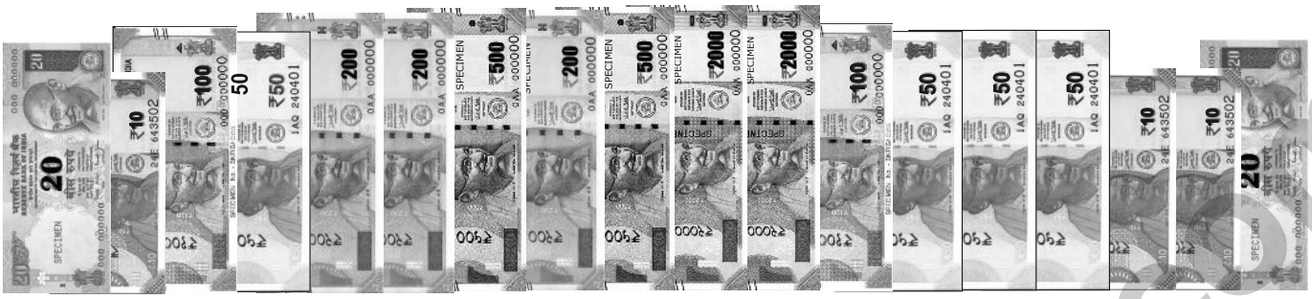

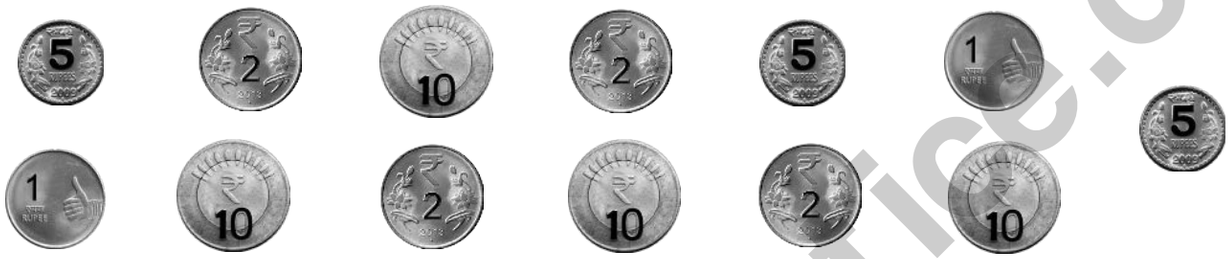

Count and write the number of notes and coins.

Number of ₹ 1 coins = 2

a) Number of ₹ 2 coins = _____

b) Number of ₹ 5 coins = _____

c) Number of ₹ 10 coins = _____

d) Number of ₹ 10 notes = _____

e) Number of ₹ 20 notes = _____

f) Number of ₹ 50 notes = _____

g) Number of ₹ 100 notes = _____

h) Number of ₹ 500 notes = _____

i) Number of ₹ 200 notes = _____

j) Number of ₹ 2000 notes = _____

k) Total number of notes = _____

www.key2practice.com

Comparison

Six children went to a zoo with their parents. There are 5 kinds of shows available in the zoo. Each child has a different choice and they choose the shows according to their choice. Help them identify their total expenditure.

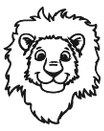

Lion show **₹ 350**

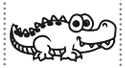

Crocodile show **₹ 450**

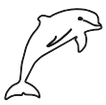

Dolphin show **₹ 190**

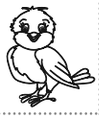

Bird show **₹ 210**

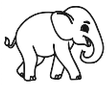

Elephant show **₹ 490**

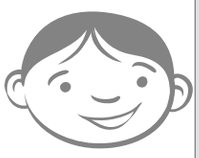

Samar

Lion show = ₹ 350

Bird show = ₹ 210

Total = ₹ 560

a)

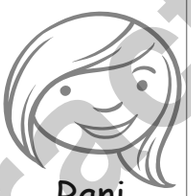

Rani

Crocodile show =

Dolphin show =

Total =

b)

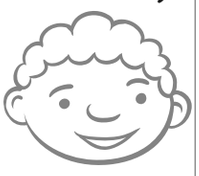

Amit

Dolphin show =

Elephant show =

Total =

c)

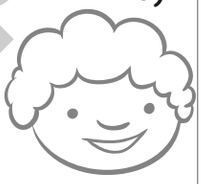

Kamal

Lion show =

Crocodile show =

Total =

d)

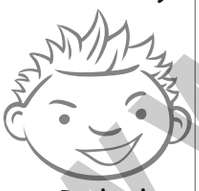

Rahul

Lion show =

Dolphin show =

Total =

e)

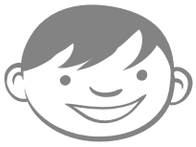

Mohit

Elephant show =

Bird show =

Total =

Arrange the names of children in an ascending order of their expenditure at the zoo.

www.key2practice.com