The 24 Hours Clock

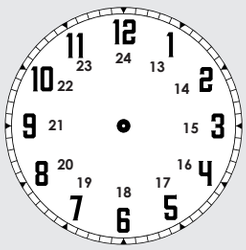

Read the clock given below and write the time in both 12 hours and 24 hours format.

In 24 hours clock

12 o' clock at noon = 12 : 00 hours

12 o' clock at midnight = 00 : 00 hours

2 : 00 am = 02 : 00 hours

2 : 00 pm = 14 : 00 hours

		12 hours clock		24 hours clock	
	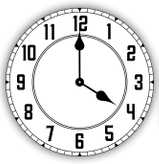	4 : 00	pm	16 : 00	hours
a)	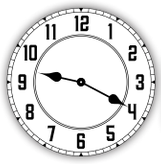		pm		hours
b)	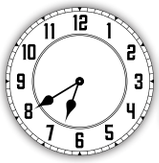		am		hours
c)	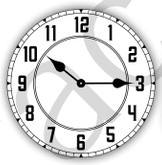		am		hours
d)	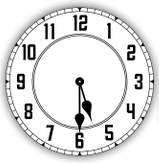		pm		hours
e)	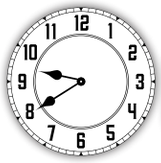		am		hours
f)	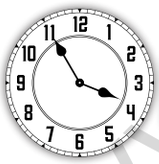		pm		hours
g)	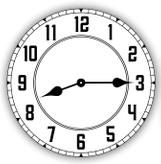		pm		hours
h)	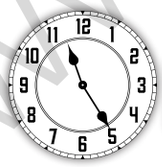		am		hours
i)	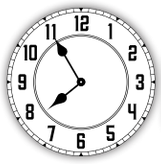		pm		hours
j)	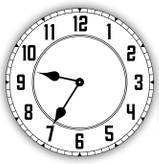		pm		hours
k)	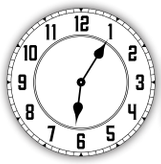		pm		hours

www.key2practice.com

Slow clock & Fast clock

Find the correct time under given circumstances.

Explanation

Fast clock	Slow clock
If a clock shows 8 : 15 and correct time is 8 :00, then it is 15 minutes fast.	If a clock shows 7 : 50 and correct time is 8 :00, then it is 10 minutes slow.

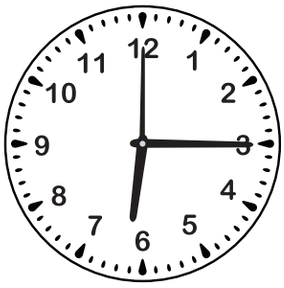

This clock is 10 minutes fast

Correct time 6 : 05

a)

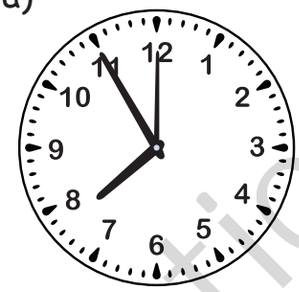

This clock is 15 minutes slow

Correct time

b)

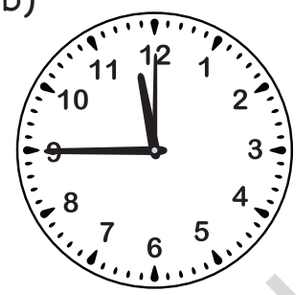

This clock is 20 minutes slow

Correct time

c)

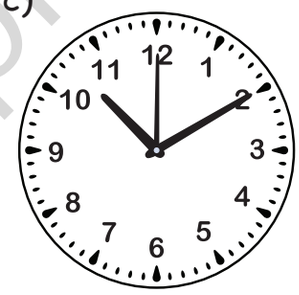

This clock is half an hour fast

Correct time

d)

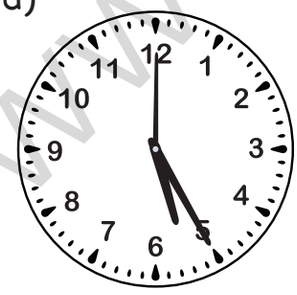

This clock is 10 minutes slow

Correct time

e)

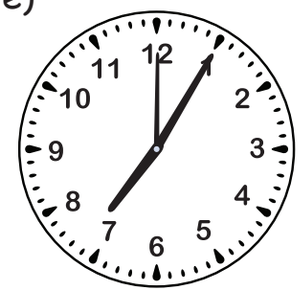

This clock is 20 minutes fast

Correct time

www.key2practice.com